Matteoppgaver - fortsett mønsteret

Tegn visere på klokkene og fortsett mønsteret - svar

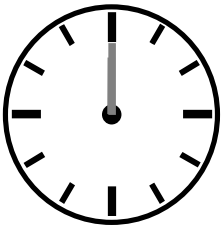

12:00

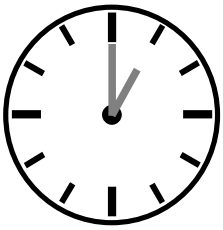

13:00

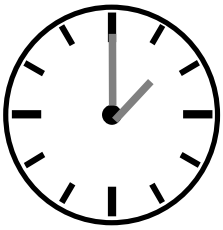

14:00

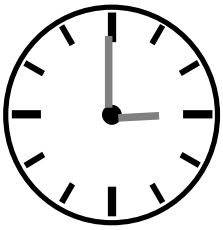

15:00

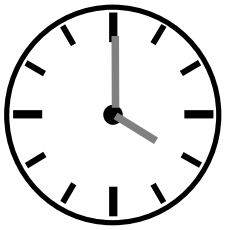

16:00

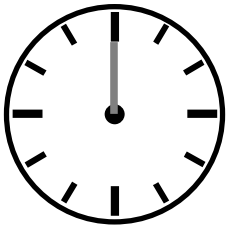

12:00

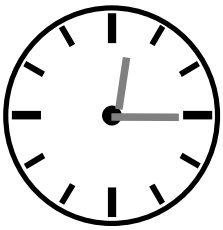

12:15

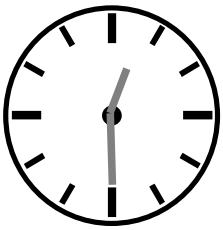

12:30

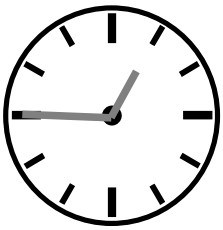

12:45

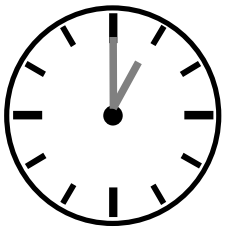

13:00

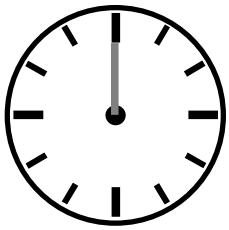

12:00

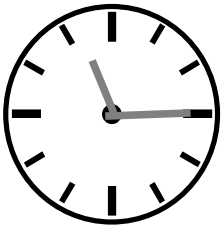

11:15

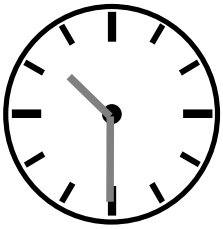

10:30

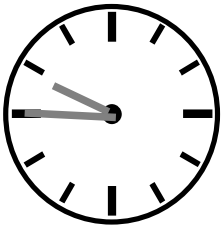

09:45

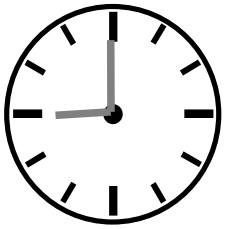

09:00

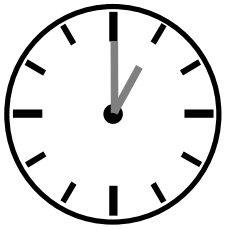

13:00

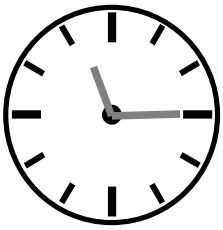

11:15

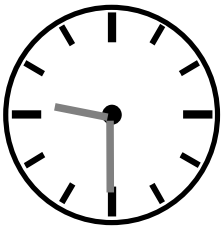

09:30

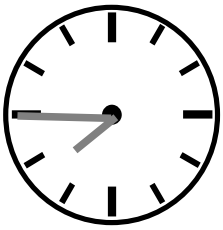

07:45

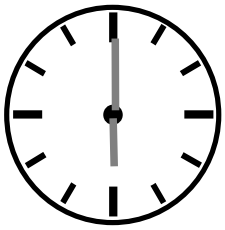

06:00